JEE (Main) 2023 Question Paper
24th January 2023 (Shift – II)

Physics

Section – A

1.

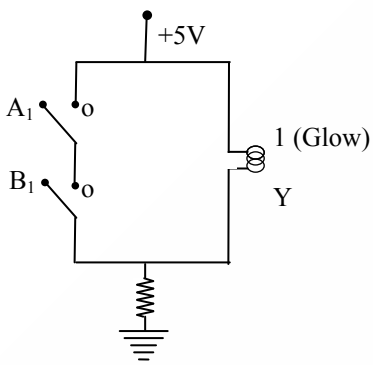

The logic gate equivalent to the given circuit diagram is:

(A) NOR (B) NAND
(C) AND (D) OR

2. The frequency (ν) of an oscillating liquid drop may depend upon radius (r) of the drop, density (ρ) of liquid and the surface tension (s) of the liquid as: $\nu = r^a \rho^b s^c$. The values of a, b and c respectively are

(A) $\left(-\frac{3}{2}, \frac{1}{2}, \frac{1}{2}\right)$ (B) $\left(\frac{3}{2}, \frac{1}{2}, -\frac{1}{2}\right)$
(C) $\left(\frac{3}{2}, -\frac{1}{2}, \frac{1}{2}\right)$ (D) $\left(-\frac{3}{2}, -\frac{1}{2}, \frac{1}{2}\right)$

3. Let γ_1 be the ratio of molar specific heat at constant pressure and molar specific heat at constant volume of a monoatomic gas and γ_2 be the similar ratio of diatomic gas. Considering the diatomic gas molecule as a rigid rotator, the ratio, $\frac{\gamma_1}{\gamma_2}$ is:

(A) $\frac{21}{25}$ (B) $\frac{27}{35}$ (C) $\frac{25}{21}$ (D) $\frac{35}{27}$

4.

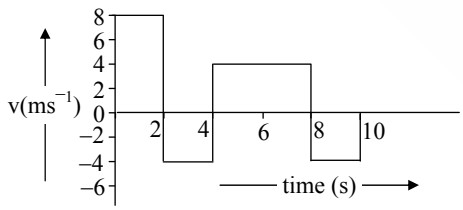

The velocity time graph of a body moving in a straight line is shown in figure.

The ratio of displacement to distance travelled by the body in time 0 to 10s is:

(A) 1 : 4 (B) 1 : 1
(C) 1 : 3 (D) 1 : 2

5. A body of mass 200g is tied to a spring of spring constant 12.5 N/m, while the other end of spring is fixed at point O. If the body moves about O in a circular path on a smooth horizontal surface with constant angular speed 5 rad/s. Then the ratio of extension in the spring to its natural length will be:

(A) 2 : 3 (B) 2 : 5
(C) 1 : 2 (D) 1 : 1

6.

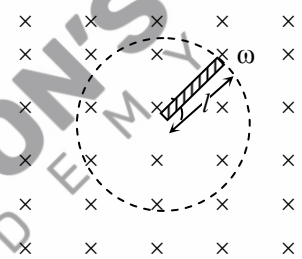

A metallic rod of length 'L' is rotated with an angular speed of 'ω' normal to a uniform magnetic field 'B' about an axis passing through one end of rod as shown in figure. The induced emf will be:

(A) $\frac{1}{2} B^2L^2\omega$ (B) $\frac{1}{4} B^2L\omega$
(C) $\frac{1}{4} BL^2\omega$ (D) $\frac{1}{2} BL^2\omega$

7. A cell of emf 90V is connected across series combination of two resistors each of 100Ω resistance. A voltmeter of resistance 400Ω is used to measure the potential difference across each resistor. The reading of the voltmeter will be:

(A) 40 V (B) 90 V
(C) 45 V (D) 80 V

8. When a beam of white light is allowed to pass through convex lens parallel to principal axis, the different colours of light converge at different point on the principle axis after refraction. This is called:

(A) Scattering
(B) Chromatic aberration
(C) Polarisation
(D) Spherical aberration

9. Given below are two statements: one is labelled as **Assertion A** and the other is labelled as **Reason R**.

Assertion A: A pendulum clock when taken to Mount Everest becomes fast.

Reason R: The value of g (acceleration due to gravity) is less at Mount Everest than its value on the surface of earth.

NEWTON'S ACADEMY

In the light of the above statements, choose the ***most appropriate*** answer from the options given below

(A) A is correct but R is not correct.
(B) A is not correct but R is correct.
(C) Both A and R are correct and R is the correct explanation of A.
(D) Both A and R are correct but R is not the correct explanation of A.

10.

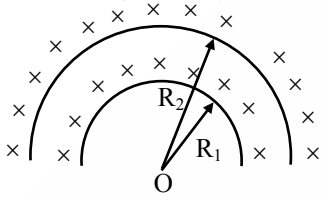

The electric potential at the centre of two concentric half rings of radii R_1 and R_2, having same linear charge density λ is:

(A) $\frac{\lambda}{\varepsilon_0}$ (B) $\frac{\lambda}{4\varepsilon_0}$ (C) $\frac{2\lambda}{\varepsilon_0}$ (D) $\frac{\lambda}{2\varepsilon_0}$

11. Match List I with List II.

	List I		List II
i.	AM Broadcast	a.	88 – 108 MHz
ii.	FM Broadcast	b.	540 – 1600 kHz
iii.	Television	c.	3.7 – 4.2 GHz
iv.	Satellite Communication	d.	54 MHz – 890 MHz

Choose the correct answer from the options given below:

(A) i – a, ii – c, iii – b, iv – d
(B) i – b, ii – a, iii – d, iv – c
(C) i – b, ii – c, iii – a, iv – d
(D) i – d, ii – c, iii – a, iv – b

12. Given below are two statements: one is labelled as **Assertion A** and the other is labelled as **Reason R**.

Assertion A: Steel is used in the construction of buildings and bridges.

Reason R: Steel is more elastic and its elastic limit is high.

In the light of above statements, choose the most appropriate answer from the options given below

(A) A is not correct but R is correct.
(B) Both A and R are correct and R is the correct explanation of A.
(C) Both A and R are correct but R is not the correct explanation of A.
(D) A is correct but R is not correct.

13. In an Isothermal change, the change in pressure and volume of a gas can be represented for three different temperature; $T_3 > T_2 > T_1$ as:

(A)
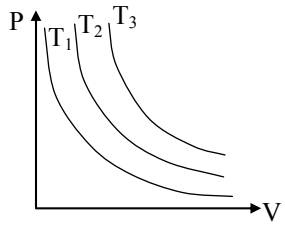

(B)
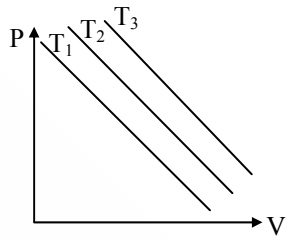

(C)
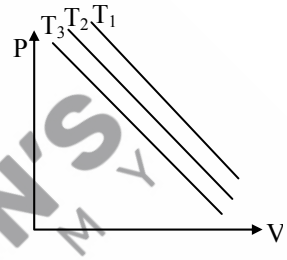

(D)
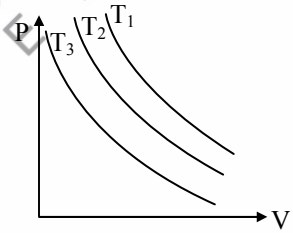

14. If two vectors $\vec{P} = \hat{i} + 2m\hat{j} + m\hat{k}$ and $\vec{Q} = 4\hat{i} - 2\hat{j} + m\hat{k}$ are perpendicular to each other. Then, the value of m will be:

(A) 3 (B) 1 (C) –1 (D) 2

15. If the distance of the earth from Sun is 1.5×10^6 km. Then the distance of an imaginary planet from Sun, if its period of revolution is 2.83 years is:

(A) 3×10^7 km (B) 3×10^6 km
(C) 6×10^6 km (D) 6×10^7 km

16. An $\propto$-particle, a proton and an electron have the same kinetic energy. Which one of the following is correct in case of their de-Broglie wavelength:

(A) $\lambda_\propto < \lambda_P < \lambda_e$ (B) $\lambda_\propto > \lambda_P < \lambda_e$
(C) $\lambda_\propto = \lambda_P = \lambda_e$ (D) $\lambda_\propto > \lambda_P > \lambda_e$

17. A long solenoid is formed by winding 70 turns cm^{-1}. If 2.0 A current flows, then the magnetic field produced inside the solenoid is _____ ($\mu_0 = 4\pi \times 10^{-7}$ TmA^{-1})

(A) 1232×10^{-4} T (B) 352×10^{-4} T
(C) 176×10^{-4} T (D) 88×10^{-4} T

NEWTON'S ACADEMY

18. A photon is emitted in transition from n = 4 to n = 1 level in hydrogen atom. The corresponding wavelength for this transition is
(given, $h = 4 \times 10^{-15}$ eVs):
(A) 974 nm (B) 941 nm
(C) 94.1 nm (D) 99.3 nm

19. Given below are two statements.
Statement I: Acceleration due to earth's gravity decreases as you go 'up' or 'down' from earth's surface.
Statement II: Acceleration due to earth's gravity is same at a height 'h' and depth 'd' from earth's surface, if h = d.
In the light of above statements, choose the ***most appropriate*** answer from the options given below
(A) Both Statement I and II are correct.
(B) Statement I is correct but statement II is incorrect.
(C) Statement I is incorrect but statement II is correct.
(D) Both Statement I and Statement II are incorrect.

20. The electric field and magnetic field components of an electromagnetic wave going through vacuum is described by
$E_x = E_0 \sin(kz - \omega t)$
$By = B_0 \sin(kz - \omega t)$
Then the correct relation between E_0 and B_0 is given by
(A) $E_0 = kB_0$ (B) $E_0B_0 = \omega k$
(C) $\omega E_0 = kB_0$ (D) $kE_0 = \omega B_0$

Section – B

Numerical Value Type Questions

21.

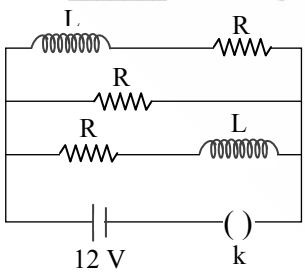

Three identical resistors with resistance R = 12 Ω and two identical inductors with self inductance L = 5 mH are connected to an ideal battery with emf of 12 V as shown in figure. The current through the battery long after the switch has been closed will be_____A.

22. A single turn current loop in the shape of a right angle triangle with sides 5 cm, 12 cm, 13 cm is carrying a current of 2 A. The loop is in a uniform magnetic field of magnitude 0.75 T whose direction is parallel to the current in the 13 cm side of the loop. The magnitude of the magnetic force on the 5 cm side will be $\frac{x}{130}$ N. The value of x is _____.

23. A body of mass 1 kg begins to move under the action of a time dependent force $\vec{F} = \left(t\hat{i} + 3t^2\hat{j}\right)$ N, where $\hat{i}$ and $\hat{j}$ are the unit vectors along x and y axis. The power developed by above force, at the time t = 2s, will be _____W.

24. A mass m attached to free end of a spring executes SHM with a period of 1s. If the mass is increased by 3 kg the period of oscillation increases by one second, the value of mass m is _____kg.

25. A Spherical ball of radius 1 mm and density 10.5 g/cc is dropped in glycerine of coefficient of viscosity 9.8 poise and density 1.5 g/cc. Viscous force on the ball when it attains constant velocity is 3696×10^{-x} N. The value of x is (Given, $g = 9.8$ m/s^2 and $\pi = \frac{22}{7}$)

26. If a copper wire is stretched to increase its length by 20%. The percentage increase in resistance of the wire is _____%.

27. A uniform solid cylinder with radius R and length L has moment of inertia I_1, about the axis of the cylinder. A concentric solid cylinder of radius $R' = \frac{R}{2}$ and length $L' = \frac{L}{2}$ is carved out of the original cylinder. If I_2 is the moment of inertia of the carved out portion of the cylinder then $\frac{I_1}{I_2} =$ _____.
(Both I_1 and I_2 are about the axis of the cylinder)

28. A convex lens of refractive index 1.5 and focal length 18 cm in air is immersed in water. The change in focal length of the lens will be _____cm.
(Given refractive index of water = $\frac{4}{3}$)

29. A parallel plate capacitor with air between the plate has a capacitance of 15 pF. The separation between the plate becomes twice and the space between them is filled with a medium of dielectric constant 3.5. Then the capacitance becomes $\frac{x}{4}$ pF. The value of x is _____.

30. The energy released per fission of nucleus of ^{240}X is 200 MeV. The energy released if all the atoms in 120 g of pure ^{240}X undergo fission is _____$\times 10^{25}$ MeV.
(Given $N_A = 6 \times 10^{23}$)

NEWTON'S ACADEMY

Chemistry

Section – A

31.

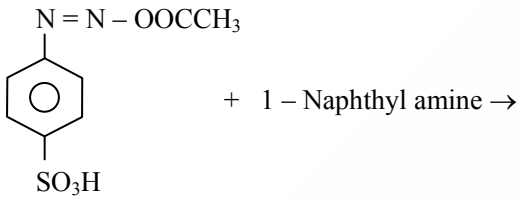

Choose the correct colour of the product for the following reaction.

(A) Red (B) White
(C) Yellow (D) Blue

32. Identify the correct statements about alkali metals.
i. The order of standard reduction potential ($M^+|M$) for alkali metal ions is Na > Rb > Li.
ii. CsI is highly soluble in water.
iii. Lithium carbonate is highly stable to heat.
iv. Potassium dissolved in concentrated liquid ammonia is blue in colour and paramagnetic.
v. All the alkali metal hydrides are ionic solids.
Choose the correct answer from the options given below:
(A) i, ii, iv only (B) iii and v only
(C) i and v only (D) i, ii and v only

33. Find out the major products from the following reactions.

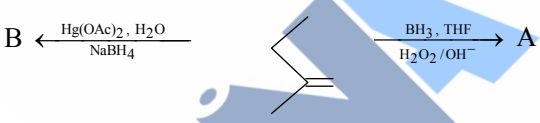

(A)

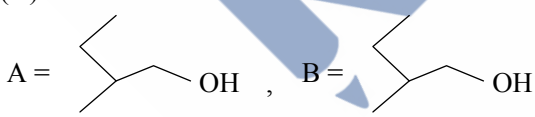

(B)

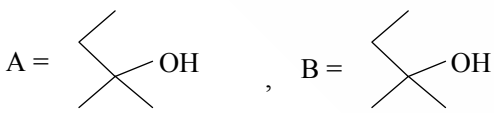

(C)

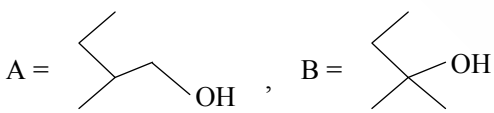

(D)

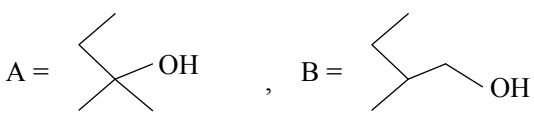

34. The metal which is extracted by oxidation and subsequent reduction from its ore is:
(A) Fe (B) Cu (C) Ag (D) Al

35. Given below are two statements, one is labelled as **Assertion A** and the other is labelled as **Reason R.**
Assertion A: Benzene is more stable than hypothetical cyclohexatriene
Reason R: The delocalized π electron cloud is attracted more strongly by nuclei of carbon atoms.
In the light of the above statements, choose the correct answer from the options given below:
(A) Both A and R are correct and R is the correct explanation of A.
(B) A is true but R is false.
(C) Both A and R are correct but R is not the correct explanation of A.
(D) A is false but R is true.

36. The number of s-electrons present in an ion with 55 protons in its unipositive state is
(A) 12 (B) 10 (C) 9 (D) 8

37. Given below are two statements:

Statement I: 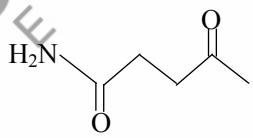

under Clemmensen reduction conditions will give HOOC 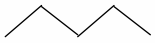

Statement II: 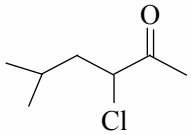

under Wolff-Kishner reduction condition will give 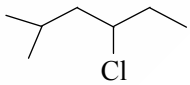

In the light of the above statements, choose the correct answer from the options given below:
(A) Both Statement I and Statement II are false.
(B) Statement I is false but Statement II is true.
(C) Statement I is true but Statement II is false.
(D) Both Statement I and Statement II are true.

38. A student has studied the decomposition of a gas AB_3 at 25°C. He obtained the following data.

p (mm Hg)	50	100	200	400
relative $t_{1/2}$(s)	4	2	1	0.5

The order of the reaction is
(A) 0 (zero) (B) 1
(C) 2 (D) 0.5

NEWTON'S ACADEMY

39. Given below are two statements:
Statement I: Pure Aniline and other arylamines are usually colourless.
Statement II: Arylamines get coloured on storage due to atmospheric reduction.
In the light of the above statements, choose the most appropriate answer from the options given below:
(A) Both Statement I and Statement II are incorrect.
(B) Statement I is incorrect but Statement II is correct.
(C) Statement I is correct but Statement II is incorrect.
(D) Both Statement I and Statement II are correct.

40. $K_2Cr_2O_7$ paper acidified with dilute H_2SO_4 turns green when exposed to
(A) Hydrogen sulphide
(B) Sulphur trioxide
(C) Sulphur dioxide
(D) Carbon dioxide

41. The hybridization and magnetic behaviour of cobalt ion in $[Co(NH_3)_6]^{3+}$ complex, respectively is
(A) d^2sp^3 and paramagnetic
(B) d^2sp^3 and diamagnetic
(C) sp^3d^2 and diamagnetic
(D) sp^3d^2 and paramagnetic

42. Choose the correct representation of conductometric titration of benzoic acid vs sodium hydroxide
(A)
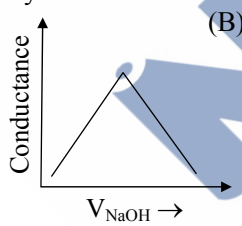

(B)
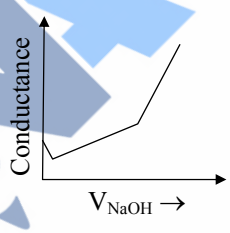

(C)
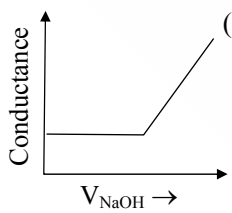

(D)
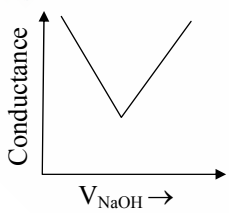

43. In which of the following reactions the hydrogen peroxide acts as a reducing agent?
(A) $Mn^{2+} + H_2O_2 \rightarrow Mn^{4+} + 2OH^-$
(B) $2Fe^{2+} + H_2O_2 \rightarrow 2Fe^{3+} + 2OH^-$
(C) $HOCl + H_2O_2 \rightarrow H_3O^+ + Cl^- + O_2$
(D) $PbS + 4\,H_2O_2 \rightarrow PbSO_4 + 4\,H_2O$

44. Which one amongst the following are good oxidizing agents?
i. Sm^{2+} ii. Ce^{2+}
iii. Ce^{4+} iv. Tb^{4+}
Choose the most appropriate answer from the options given below:
(A) i and ii only (B) iii only
(C) iii and iv only (D) iv only

45. Given below are two statements, one is labelled as **Assertion A** and the other is labelled as **Reason R.**
Assertion A: Beryllium has less negative value of reduction potential compared to the other alkaline earth metals.
Reason R: Beryllium has large hydration energy due to small size of Be^{2+} but relatively large value of atomization enthalpy.
In the light of the above statements, choose the most appropriate answer from the options given below
(A) A is not correct but R is correct.
(B) Both A and R are correct and R is the correct explanation of A.
(C) A is correct but R is not correct
(D) Both A and R are correct but R is not the correct explanation of A.

46.
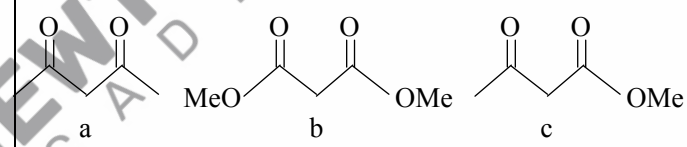

(A) Both a and c (B) c only
(C) b only (D) a only

47. Correct statement is:
(A) An average human being consumes equal amount of food and air
(B) An average human being consumes more food than air
(C) An average human being consumes 100 times more air than food
(D) An average human being consumes nearly 15 times more air than food

48. What is the number of unpaired electron(s) in the highest occupied molecular orbital of the following species: N_2 ; N_2^+ ; O_2 ; O_2^+ ?
(A) 2, 1, 0, 1 (B) 0, 1, 0, 1
(C) 0, 1, 2, 1 (D) 2, 1, 2, 1

49. Match List I with List II

List I Type		List II Name	
i.	Antifertility drug	a.	Norethindrone
ii.	Tranquilizer	b.	Meprobomate
iii.	Antihistamine	c.	Seldane
iv.	Antibiotic	d.	Ampicillin

Choose the correct answer from the options given below:

(A) i - a, ii - c, iii - b, iv - d
(B) i - a, ii - b, iii - c, iv - d
(C) i - b, ii - a, iii - c, iv - d
(D) i - d, ii - c, iii - b, iv - a

50. Which of the following cannot be explained by crystal field theory?
(A) Magnetic properties of transition metal complexes
(B) Colour of metal complexes
(C) Stability of metal complexes
(D) The order of spectrochemical series

Section – B

Numerical Value Type Questions

51. The number of statement/s which are the characteristics of physisorption is _____
i. It is highly specific in nature
ii. Enthalpy of adsorption is high
iii. It decreases with increase in temperature
iv. It results into unimolecular layer
v. No activation energy is needed

52. Total number of tripeptides possible by mixing of valine and proline is _____.

53.

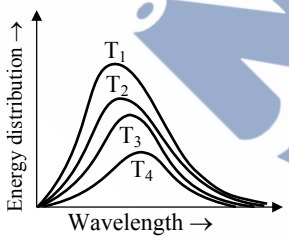

Following figure shows spectrum of an ideal black body at four different temperatures. The number of **correct** statement/s from the following is _____.

i. $T_4 > T_3 > T_2 > T_1$
ii. The black body consists of particles performing simple harmonic motion.
iii. The peak of spectrum shifts to shorter wavelength as temperature increases.
iv. $\frac{T_1}{\nu_1} = \frac{T_2}{\nu_2} = \frac{T_3}{\nu_3} \neq$ constant
v. The given spectrum could be explained using quantisation of energy.

54. Maximum number of isomeric monochloro derivatives which can be obtained from 2,2,5,5-tetramethylhexane by chlorination is _____

55.

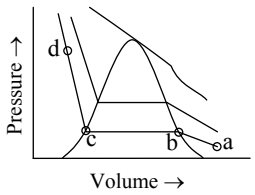

The number of statement/s, which are **correct** with respect to the compression of carbon dioxide from point (a) in the Andrews isotherm from the following is _____

i. Carbon dioxide remains as a gas upto point (b)
ii. Liquid carbon dioxide appears at point (c)
iii. Liquid and gaseous carbon dioxide coexist between points (b) and (c)
iv. As the volume decreases from (b) to (c), the amount of liquid decreases

56. The total pressure observed by mixing two liquids A and B is 350 mm Hg when their mole fractions are 0.7 and 0.3 respectively.
The total pressure becomes 410 mm Hg if the mole fractions are changed to 0.2 and 0.8 respectively for A and B. The vapour pressure of pure A is _____ mm Hg. (Nearest integer)
Consider the liquids and solutions behave ideally.

57. The number of units, which are used to express concentration of solutions from the following is _____
Mass percent, Mole, Mole fraction, Molarity, ppm, Molality

58. Sum of π– bonds present in peroxodisulphuric acid and pyrosulphuric acid is _____

59.

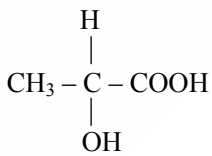

If the pKa of lactic acid is 5, then the pH of 0.005 M calcium lactate solution at 25° C is _____ $\times 10^{-1}$ (Nearest integer)

Lactic acid

60.

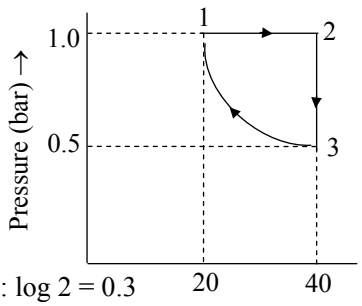

One mole of an ideal monoatomic gas is subjected to changes as shown in the graph. The magnitude of the work done (by the system or on the system) is _____ J (nearest integer)

Give: log 2 = 0.3
ln 10 = 2.3

Mathematics

Section – A

61. The set of all values of a for which $\lim_{x\to a}([x-5]-[2x+2])=0$, where $[\alpha]$ denotes the greatest integer less than or equal to α is equal to
(A) $(-7.5, -6.5]$ (B) $[-7.5, -6.5)$
(C) $(-7.5, -6.5)$ (D) $[-7.5, -6.5]$

62. Let A be a 3×3 matrix such that $|\text{adj}\ (\text{adj}(\text{adj}\ A))| = 12^4$. Then $|A^{-1}\text{adj}\ A|$ is equal to
(A) $\sqrt{6}$ (B) 1
(C) $2\sqrt{3}$ (D) 12

63. If $f(x) = x^3 - x^2 f'(1) + xf''(2) - f'''(3)$, $x \in R$, then
(A) $3f(1) + f(2) = f(3)$
(B) $2f(0) - f(1) + f(3) = f(2)$
(C) $f(1) + f(2) + f(3) = f(0)$
(D) $f(3) - f(2) = f(1)$

64. The value of $\left(\dfrac{1+\sin\frac{2\pi}{9}+i\cos\frac{2\pi}{9}}{1+\sin\frac{2\pi}{9}-i\cos\frac{2\pi}{9}}\right)^3$ is
(A) $\frac{1}{2}(1-i\sqrt{3})$ (B) $\frac{1}{2}(\sqrt{3}+i)$
(C) $-\frac{1}{2}(1-i\sqrt{3})$ (D) $-\frac{1}{2}(\sqrt{3}-i)$

65. If the foot of the perpendicular drawn from (1, 9, 7) to the line passing through the point (3, 2, 1) and parallel to the planes $x + 2y + z = 0$ and $3y - z = 3$ is (α, β, γ), then $\alpha + \beta + \gamma$ is equal to
(A) 1 (B) 5
(C) 3 (D) –1

66. Let $\vec{\alpha} = 4\hat{i}+3\hat{j}+5\hat{k}$ and $\vec{\beta} = \hat{i}+2\hat{j}-4\hat{k}$. Let $\vec{\beta}_1$ be parallel to $\vec{\alpha}$ and $\vec{\beta}_2$ be perpendicular to $\vec{\alpha}$. If $\vec{\beta} = \vec{\beta}_1 + \vec{\beta}_2$, then the value of $5\vec{\beta}_2 \cdot (\hat{i}+\hat{j}+\hat{k})$ is
(A) 6 (B) 11
(C) 9 (D) 7

67. Let the plane containing the line of intersection of the planes P1 : $x + (\lambda + 4)y + z = 1$ and P2: $2x + y + z = 2$ pass through the points (0, 1, 0) and (1, 0, 1). Then the distance of the point $(2\lambda, \lambda, -\lambda)$ from the plane P2 is
(A) $5\sqrt{6}$ (B) $2\sqrt{6}$
(C) $4\sqrt{6}$ (D) $3\sqrt{6}$

68. Let $y = y(x)$ be the solution of the differential equation $(x^2 - 3y^2)\,dx + 3xy\,dy = 0$, $y(1) = 1$. Then $6y^2(e)$ is equal to
(A) $3e^2$ (B) $2e^2$
(C) e^2 (D) $\frac{3}{2}e^2$

69. The equations of the sides AB and AC of a triangle ABC are $(\lambda + 1)x + \lambda y = 4$ and $\lambda x + (1 - \lambda)y + \lambda = 0$ respectively. Its vertex A is on the y-axis and its orthocentre is (1, 2). The length of the tangent from the point C to the part of the parabola $y^2 = 6x$ in the first quadrant is:
(A) $\sqrt{6}$ (B) 4
(C) 2 (D) $2\sqrt{2}$

70. If $f(x) = \dfrac{2^{2x}}{2^{2x}+2}$, $x \in R$, then $f\left(\frac{1}{2023}\right) + f\left(\frac{2}{2023}\right) + \ldots + f\left(\frac{2022}{2023}\right)$ is equal to
(A) 2010 (B) 1011
(C) 2011 (D) 1010

71. Let the six numbers $a_1, a_2, a_3, a_4, a_5, a_6$, be in A.P. and $a_1 + a_3 = 10$. If the mean of these six numbers is $\frac{19}{2}$ and their variance is σ^2, then $8\sigma^2$ is equal to:
(A) 210 (B) 220
(C) 200 (D) 105

72. Let $f(x)$ be a function such that $f(x + y) = f(x)\cdot f(y)$ for all $x, y \in N$. If $f(1) = 3$ and $\sum_{k=1}^{n} f(k) = 3279$, then the value of n is
(A) 9 (B) 8
(C) 7 (D) 6

73. If $\left({}^{30}C_1\right)^2 + 2\left({}^{30}C_2\right)^2 + 3\left({}^{30}C_3\right)^2 + \ldots + 30\left({}^{30}C_{30}\right)^2 = \dfrac{\alpha 60!}{(30!)^2}$ then α is equal to:
(A) 30 (B) 60
(C) 10 (D) 15

74. Let p and q be two statements.
Then $\sim(p \wedge (p \Rightarrow \sim q))$ is equivalent to
(A) $p \vee (p \wedge (\sim q))$ (B) $(\sim p) \vee q$
(C) $p \vee (p \wedge q)$ (D) $p \vee ((\sim p) \wedge q)$

75. The number of real solutions of the equation $3\left(x^2+\frac{1}{x^2}\right) - 2\left(x+\frac{1}{x}\right) + 5 = 0$, is
(A) 2 (B) 4
(C) 0 (D) 3

NEWTON'S ACADEMY

76. The number of square matrices of order 5 with entries from the set {0, 1}, such that the sum of all the elements in each row is 1 and the sum of all the elements in each column is also 1, is
(A) 225 (B) 125
(C) 150 (D) 120

77. $\int_{\frac{3\sqrt{2}}{4}}^{\frac{3\sqrt{3}}{4}} \frac{48}{\sqrt{9-4x^2}}\,dx$ is equal to
(A) $\frac{\pi}{2}$ (B) $\frac{\pi}{6}$ (C) 2π (D) $\frac{\pi}{3}$

78. The locus of the mid points of the chords of the circle C_1: $(x-4)^2 + (y-5)^2 = 4$ which subtend an angle θ_1 at the centre of the circle C_1, is a circle of radius r_1. If $\theta_1 = \frac{\pi}{3}$, $\theta_3 = \frac{2\pi}{3}$ and $r_1^2 = r_2^2 + r_3^2$, then θ_2 is equal to
(A) $\frac{\pi}{2}$ (B) $\frac{\pi}{4}$ (C) $\frac{3\pi}{4}$ (D) $\frac{\pi}{6}$

79. If the system of equations
$x + 2y + 3z = 3$
$4x + 3y - 4z = 4$
$8x + 4y - \lambda z = 9 + \mu$
has infinitely many solutions, then the ordered pair (λ, μ) is equal to:
(A) $\left(\frac{72}{5}, -\frac{21}{5}\right)$ (B) $\left(-\frac{72}{5}, -\frac{21}{5}\right)$
(C) $\left(\frac{72}{5}, \frac{21}{5}\right)$ (D) $\left(-\frac{72}{5}, \frac{21}{5}\right)$

80. The number of integers, greater than 7000 that can be formed, using the digits 3, 5, 6, 7, 8 without repetition, is
(A) 120 (B) 168
(C) 48 (D) 220

Section – B

Numerical Value Type Questions

81. The equations of the sides AB, BC and CA of a triangle ABC are: $2x + y = 0$, $x + py = 21a$, $(a \neq 0)$ and $x - y = 3$ respectively. Let P(2, a) be the centroid of ΔABC. Then $(BC)^2$ is equal to

82. Three urns A, B and C contain 4 red, 6 black; 5 red, 5 black; and λ red, 4 black balls respectively. One of the urns is selected at random and a ball is drawn. If the ball drawn is red and the probability that it is drawn from urn C is 0.4 then the square of the length of the side of the largest equilateral triangle, inscribed in the parabola $y^2 = \lambda x$ with one vertex at the vertex of the parabola, is

83. If $\frac{1^3 + 2^3 + 3^3 + \ldots \text{up to n terms}}{1\cdot 3 + 2\cdot 5 + 3\cdot 7 + \ldots \text{up to n terms}} = \frac{9}{5}$, then the value of n is

84. If the area of the region bounded by the curves $y^2 - 2y = -x$, $x + y = 0$ is A, then 8A is equal to _____.

85. Let f be a differentiable function defined on $\left[0, \frac{\pi}{2}\right]$ such that $f(x) > 0$ and $f(x) + \int_0^x f(t)\sqrt{1-(\log_e f(t))^2}\,dt = e$, $\forall x \in \left[0, \frac{\pi}{2}\right]$.
Then $\left(6\log_e f\left(\frac{\pi}{6}\right)\right)^2$ is equal to _____.

86. The minimum number of elements that must be added to the relation R = {(a, b), (b, c), (b, d)} on the set {a, b, c, d} so that it is an equivalence relation, is _____.

87. Let $S = \{\theta \in [0, 2\pi) : \tan(\pi\cos\theta) + \tan(\pi\sin\theta) = 0\}$.
Then $\sum_{\theta \in S} \sin^2\left(\theta + \frac{\pi}{4}\right)$ is equal to _____.

88. Let the sum of the coefficients of the first three terms in the expansion of $\left(x - \frac{3}{x^2}\right)^n$, $x \neq 0$. $n \in N$, be 376. Then the coefficient of x^4 is _____.

89. Let $\vec{a} = \hat{i} + 2\hat{j} + \lambda\hat{k}$, $\vec{b} = 3\hat{i} - 5\hat{j} - \lambda\hat{k}$, $\vec{a}\cdot\vec{c} = 7$, $2\vec{b}\cdot\vec{c} + 43 = 0$, $\vec{a}\times\vec{c} = \vec{b}\times\vec{c}$. Then $|\vec{a}\cdot\vec{b}|$ is equal to

90. If the shortest distance between the lines
$\frac{x+\sqrt{6}}{2} = \frac{y-\sqrt{6}}{3} = \frac{z-\sqrt{6}}{4}$ and
$\frac{x-\lambda}{3} = \frac{y-2\sqrt{6}}{4} = \frac{z+2\sqrt{6}}{5}$ is 6, then the square of sum of all possible values of λ is

NEWTON'S ACADEMY